Pangalan : _____ Petsa : _____ Marka: _____

SAMA – SAMA TAYO KAIBIGAN

PANUTO : Isulat ang ***addition sentence*** ng mga larawan.

1. 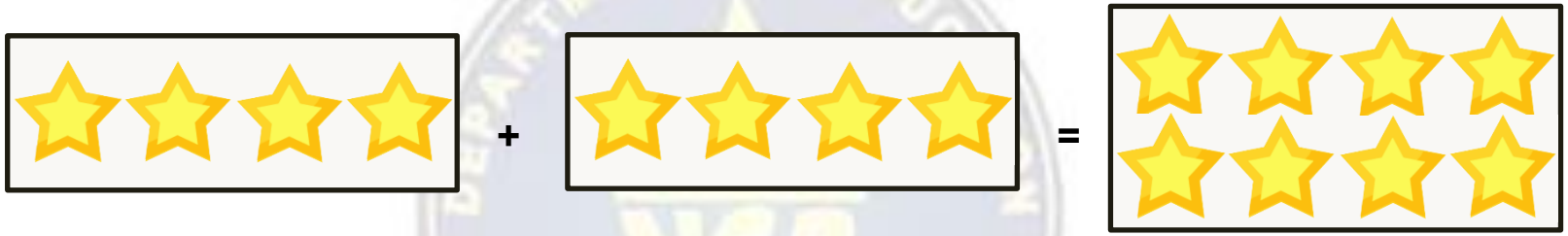

_____ + _____ = _____

2. 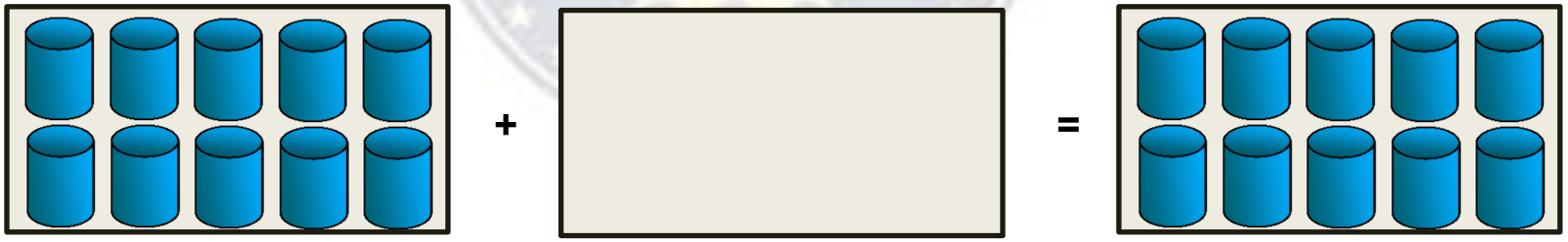

_____ + _____ = _____

(This is a Government Property. Not For Sale.)

3.

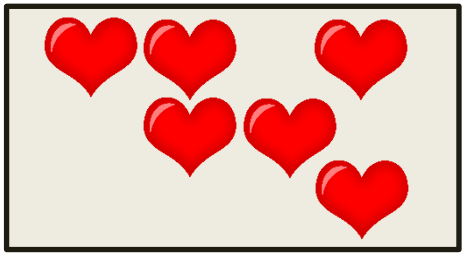

+

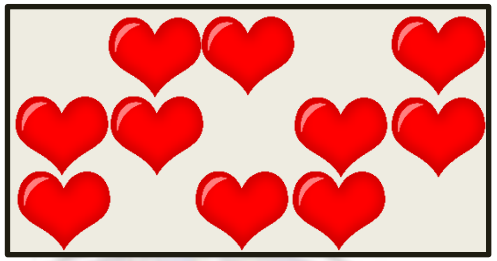

=

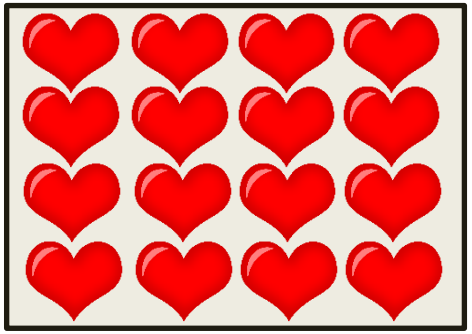

+ _____ + _____ = _____

4.

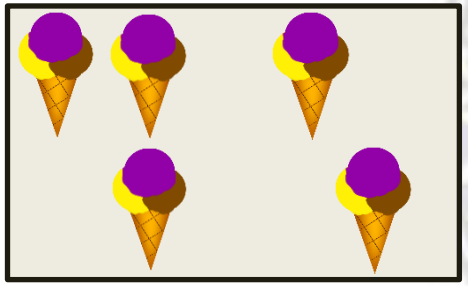

+

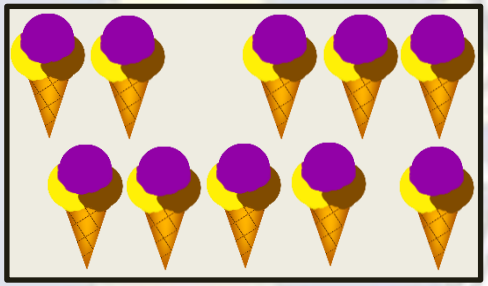

=

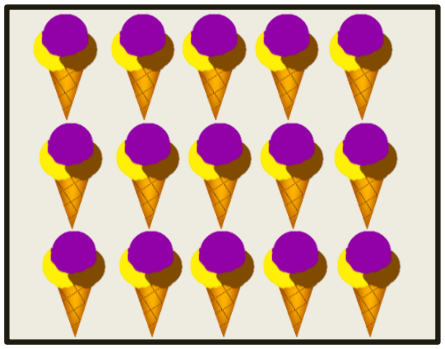

+ _____ + _____ = _____

5.

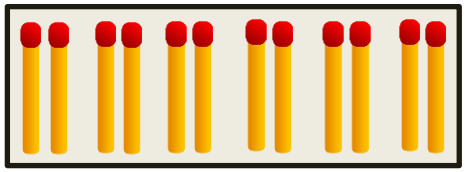

+

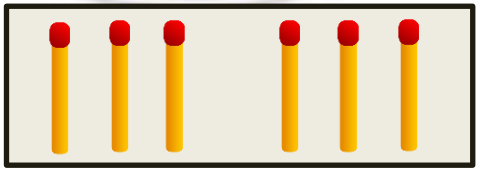

=

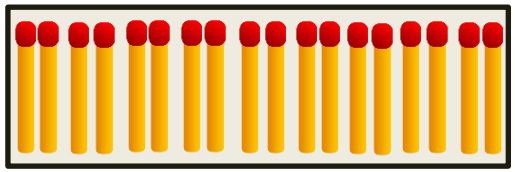

+ _____ + _____ = _____

Week 1

Kasanayan:

Visualizes and adds two one-digit numbers with sums up to 18 using the order and zero properties of addition

M1NS-IIa- 18.1 and 18.2

(This is a Government Property. Not For Sale.)

PANUTO: Kulayan ng pula ang lata na nagpapakita ng tamang ***addition sentence***.

1. **7 + 6 = 13**
2. **9 + 6 = 15**
3. **5 + 7 = 11**
4. **7 + 8 = 14**
5. **5 + 8 = 13**
6. **8 + 0 = 18**
7. **7 + 9 = 17**
8. **9 + 9 = 18**
9. **8 + 8 = 16**

Week 1
Kasanayan:
Visualizes and adds two one-digit numbers with sums up to 18 using the order and zero properties of addition
M1NS-IIa- 18.1 and 18.2

(This is a Government Property. Not For Sale.)