Pangalan : _____ Petsa : _____ Marka: _____

MAY KASAMA PA AKO

PANUTO : Iguhit ang tamang sagot sa bawat aytem.

1. Mula sa

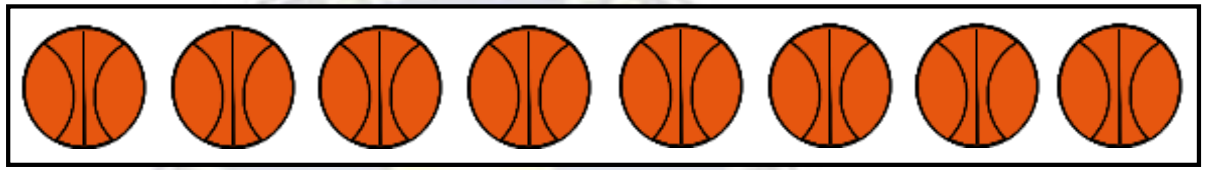

alisin ang

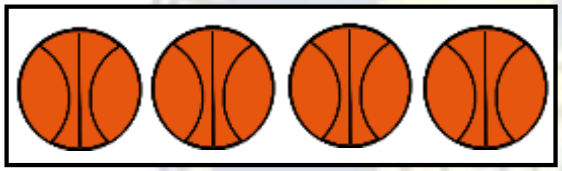

=

2. Mula sa

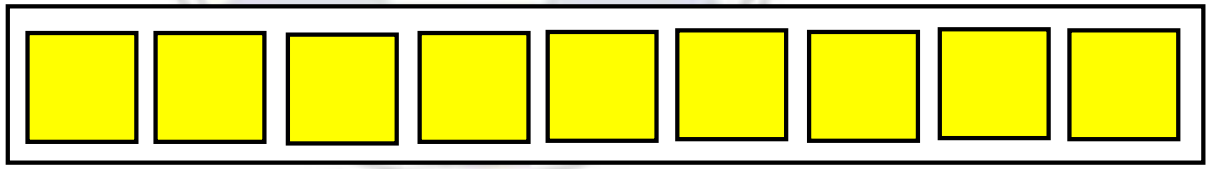

binawasan ng _____ ang natira ay

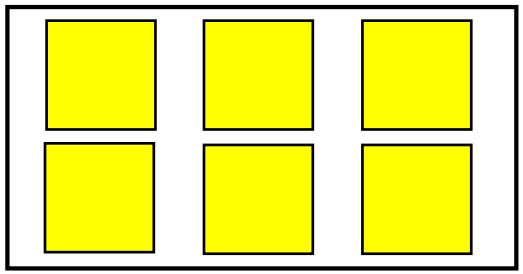

Week 5
Kasanayan:
Illustrates subtraction as"taking away" elements of sets. M1NS-IIe-28.1 1

(This is a Government Property. Not For Sale.)

3. Ilan ang dapat dito

kung binawasan ng

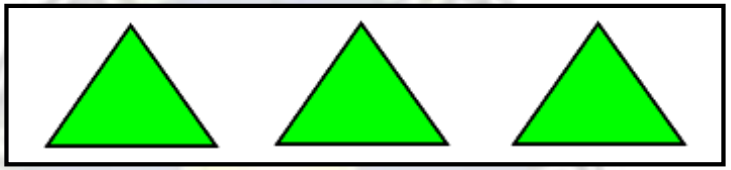

ang matitira ay

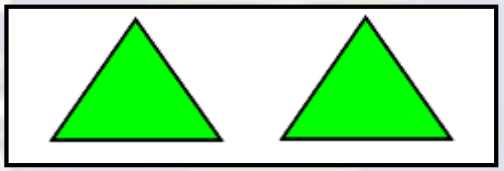

(This is a Government Property. Not For Sale.)

Panuto: Punan ng mga larawan ang bawat bilang

1. 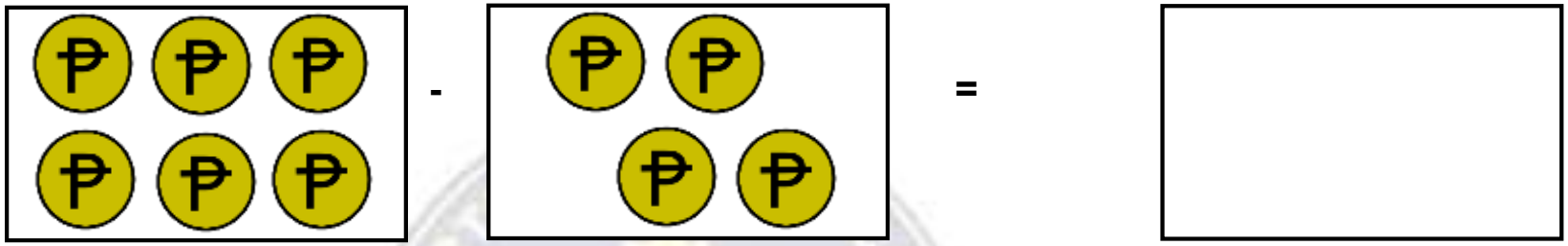

2. 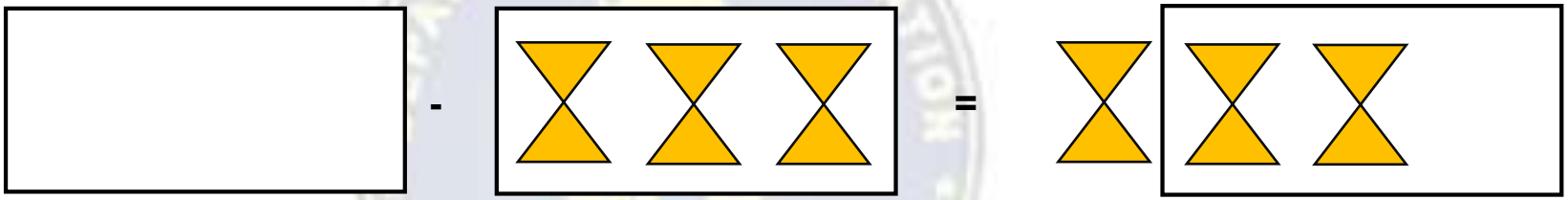

3. 8888888 - _____ = 8888

4. 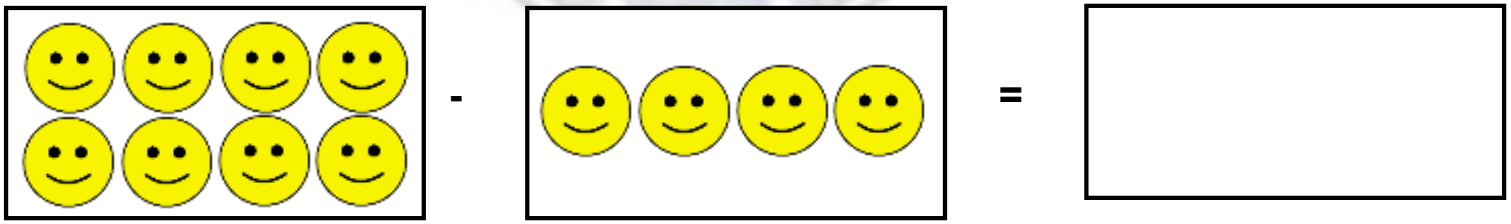

(This is a Government Property. Not For Sale.)